NUMERATION ET CALCUL

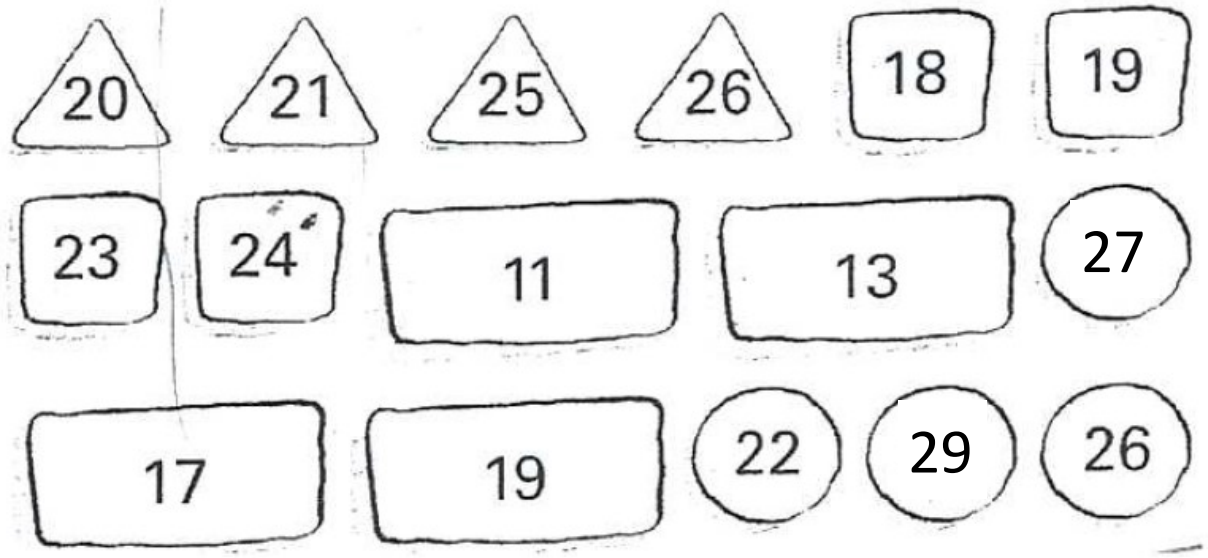

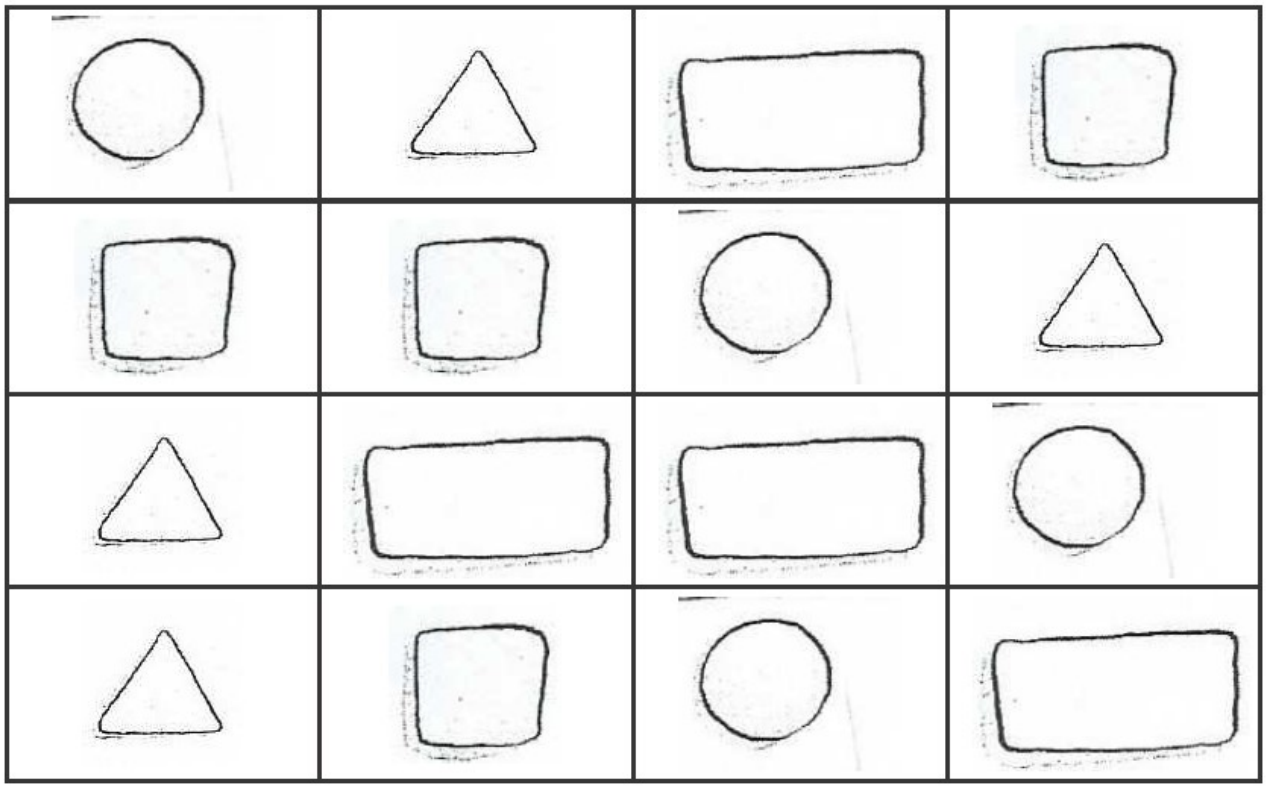

Placez les nombres dans les jetons pour obtenir une somme de 85 sur chaque ligne et colonne.

Série bleue *Numération et calcul*

22	26	13	24
18	19	27	21
20	17	19	29
25	23	26	11